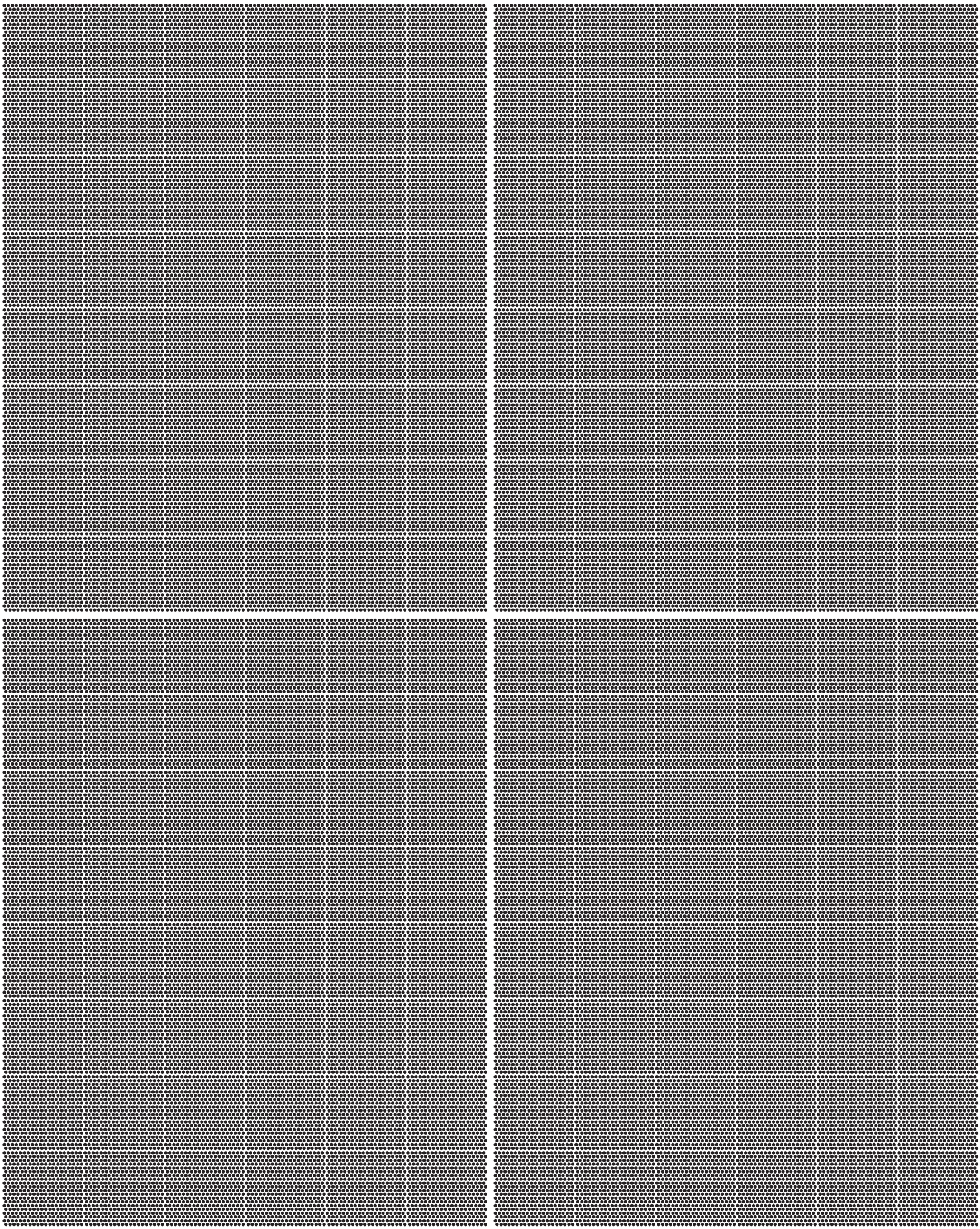

Each block has 400 dots.

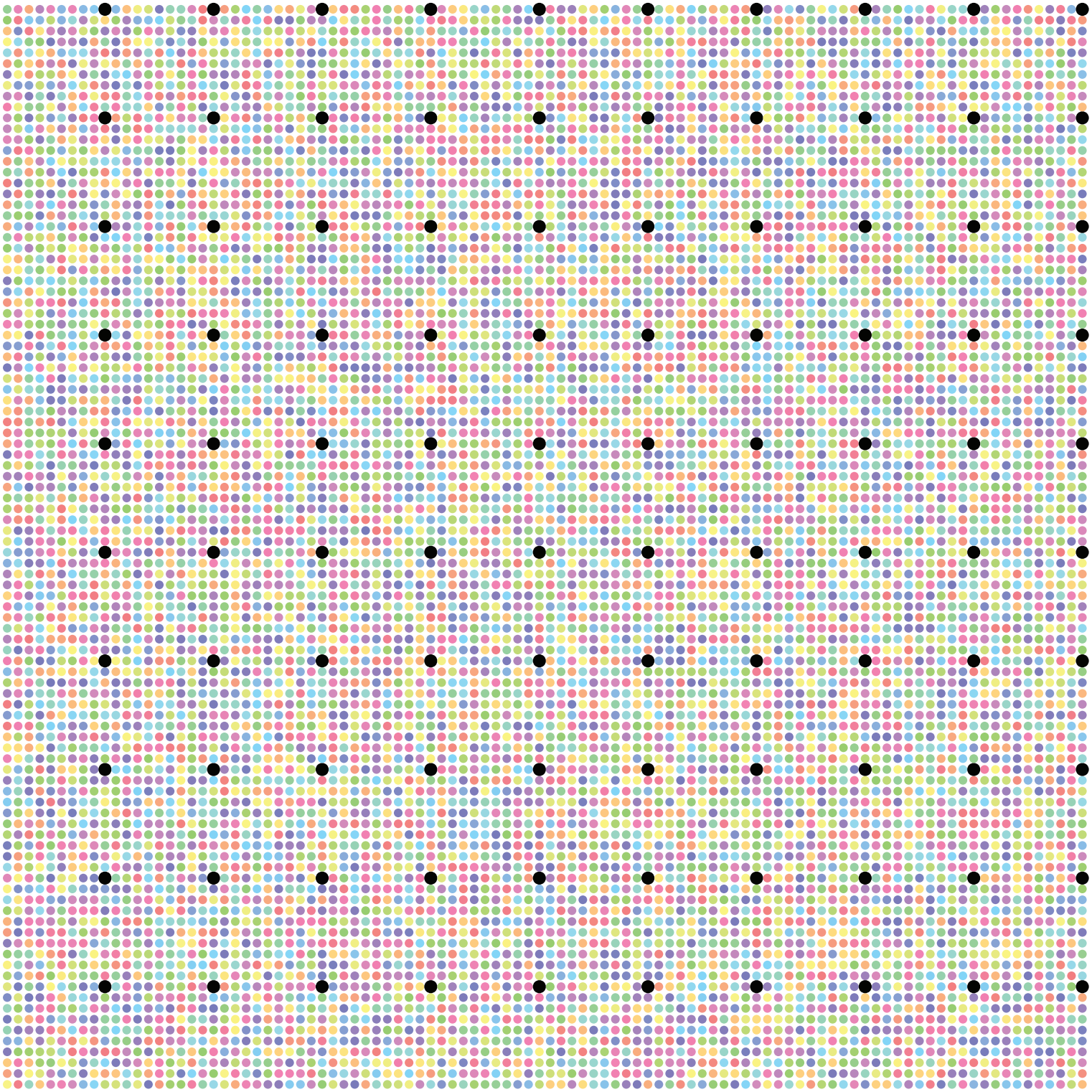

This page has 4 x 6 x 8 x 400 = 76,800 dots on it.

10,000 dots!!

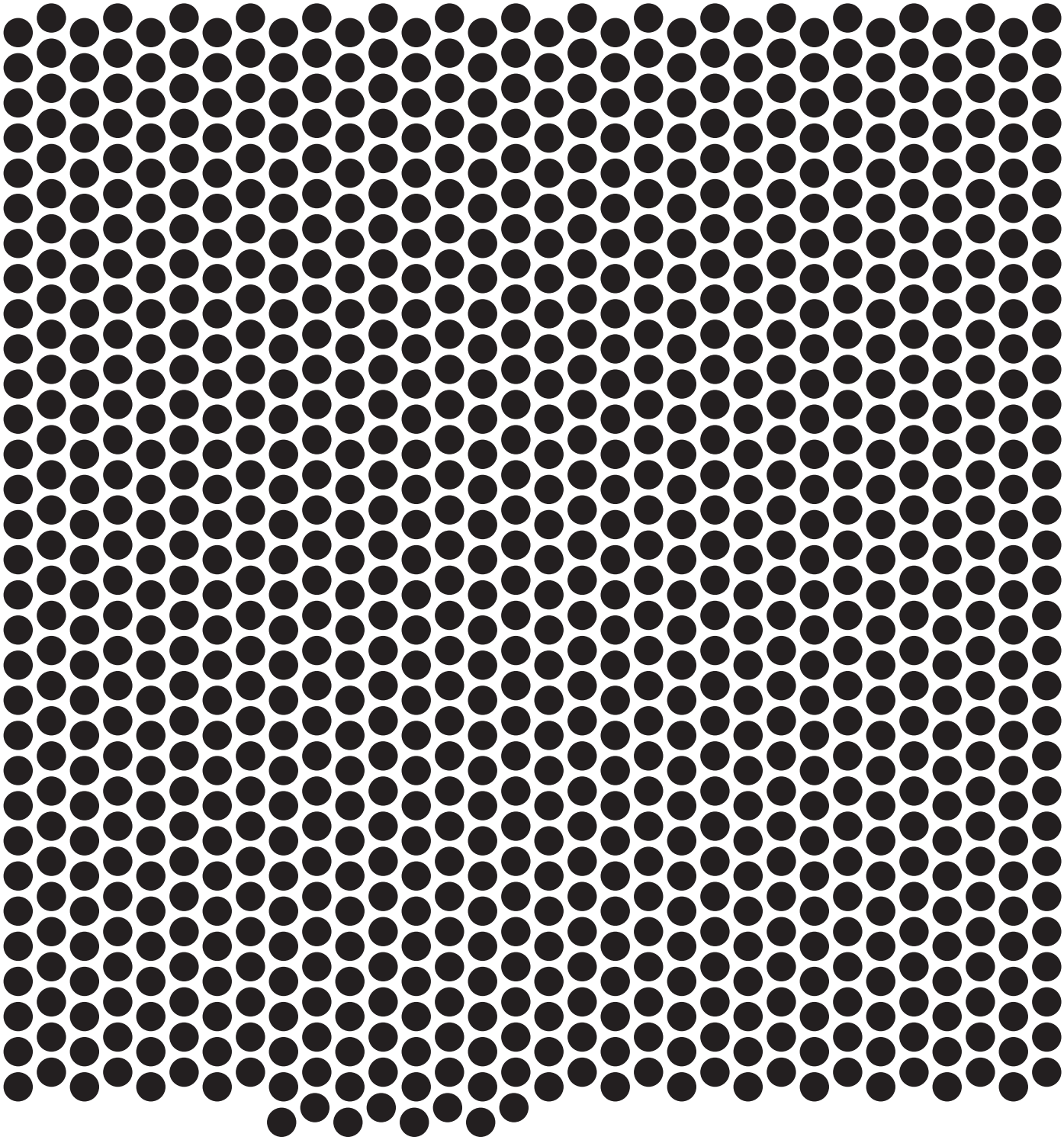

How many pages would have 1,000,000 dots on them?

1000 dots!!

How many pages would have 1,000,000 dots on them?